		ANSWER
37	Which one of the five is least like the other four? (A) (B) (C) (D) (E)	
38	Which one of the five makes the best comparison? Belt is to buckle as shoe is to: SOCK TOE FOOT LACE SOLE	
39	Which one of the five designs is least like the other four? (A) (B) (C) (D) (E)	
40	John received $.41 change from a purchase in the drugstore. If he received six coins, three of the coins had to be: PENNIES NICKLES DIMES QUARTERS HALF-DOLLARS	
41	Which one of the five designs is least like the other four? (A) (B) (C) (D) (E)	
42	IF you rearrange the letters "MANGERY", you would have the name of a: OCEAN COUNTRY STATE CITY ANIMAL	
43	Which one of the five designs makes the best comparison? is to as is to: (A) (B) (C) (D) (E)	
44	"If all Wargs are Twerps and no Twerps are Gollums, then no Gollums are definitely Wargs." This statement is: TRUE FALSE NEITHER	
45	Which one of the five is least like the other four? HORSE KANGAROO ZEBRA DEER DONKEY	
46	Which one of the designs does not belong in the following series? (A) A B D C (B) E F H G (C) I J L K (D) M N O P (E) Q R T S	
47	Which one of the five makes the best comparison? Finger is to hand as leaf is to: TREE BRANCH BLOSSOM TWIG BARK	
48	"John's mother sent him to the store to get 9 large cans of peaches. John could only carry 2 cans at a time. How many trips to the store did John have to make? 4 4½ 5 ½ 6	